Name:

Counting

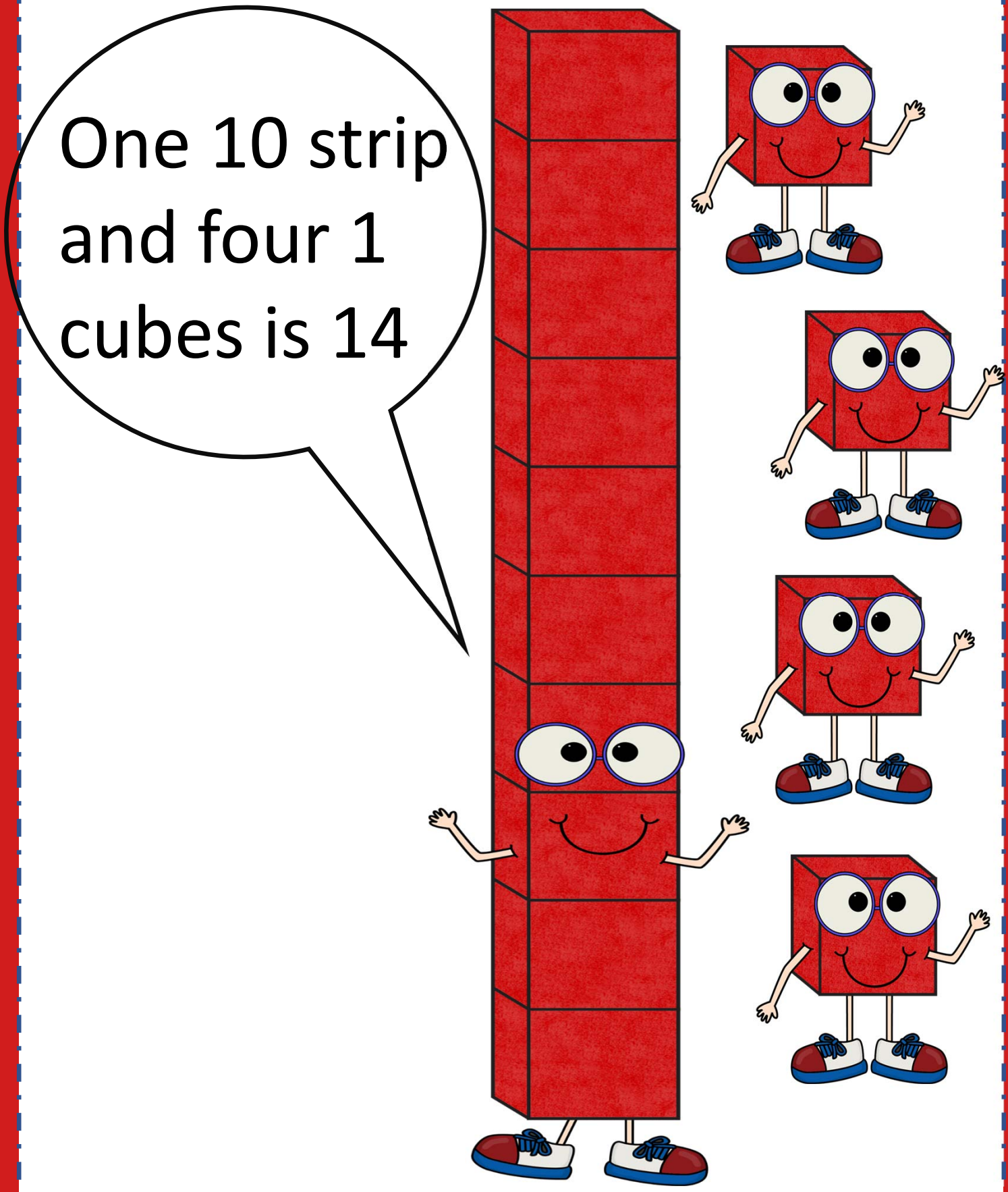

https://worksheetplace.com Clipart: https://scrappindoodles.ca